Fractions - True or False

For each of the following statements, decide if they are True or False. Given a reason for each statement.

Question	Statement	True or False?	Reason
(a)	A fraction is a small part of something larger.		
(b)	Fractions are greater than zero but less than one.		
(c)	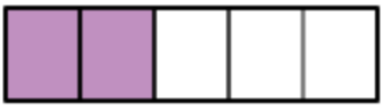 This diagram shows $\frac{2}{3}$.		
(d)	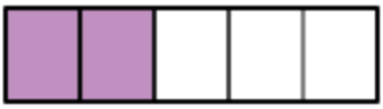 This diagram shows $\frac{2}{5}$.		

Fractions - True or False

For each of the following statements, decide if they are True or False. Given a reason for each statement.

Question	Statement	True or False?	Reason
(e)	$\frac{1}{8}$ is bigger than $\frac{1}{5}$.		
(f)	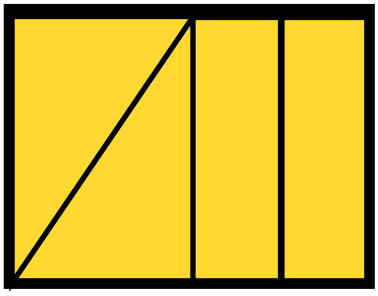 The diagram is split into quarters.		
(g)	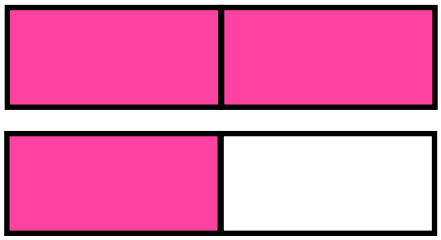 The diagram shows $\frac{3}{4}$.		
(h)	In fractions, the numerator is always smaller than the denominator.		